BRITISH SCIENCE WEEK

8th – 14th March 2021

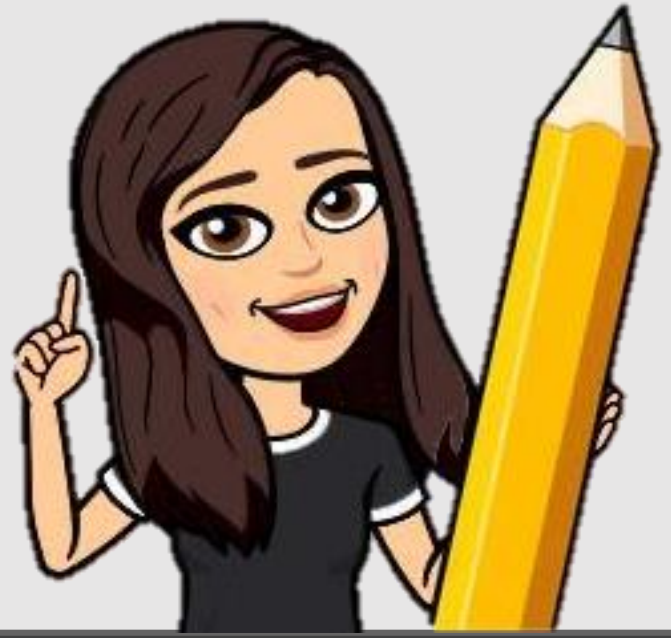

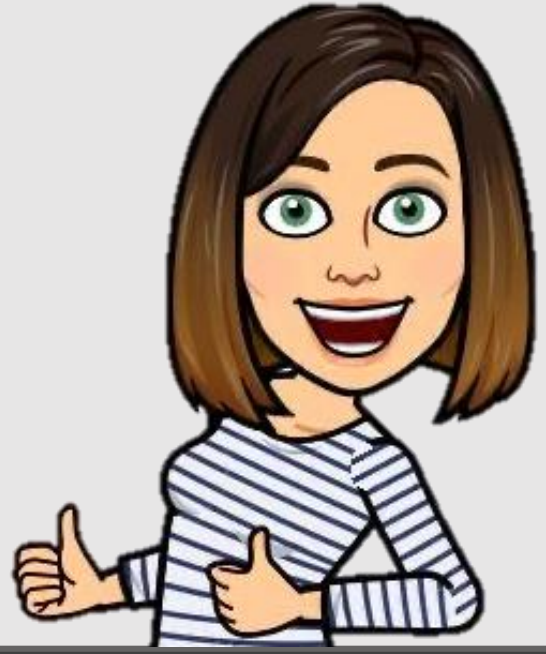

#BSW21 #STEMGlasgow

Let's kick off #BSW21 with an out of this world challenge. Correctly label each of the planets then use them to complete the sudoku grid on the left. Tweet your answer using #STEMGlasgow

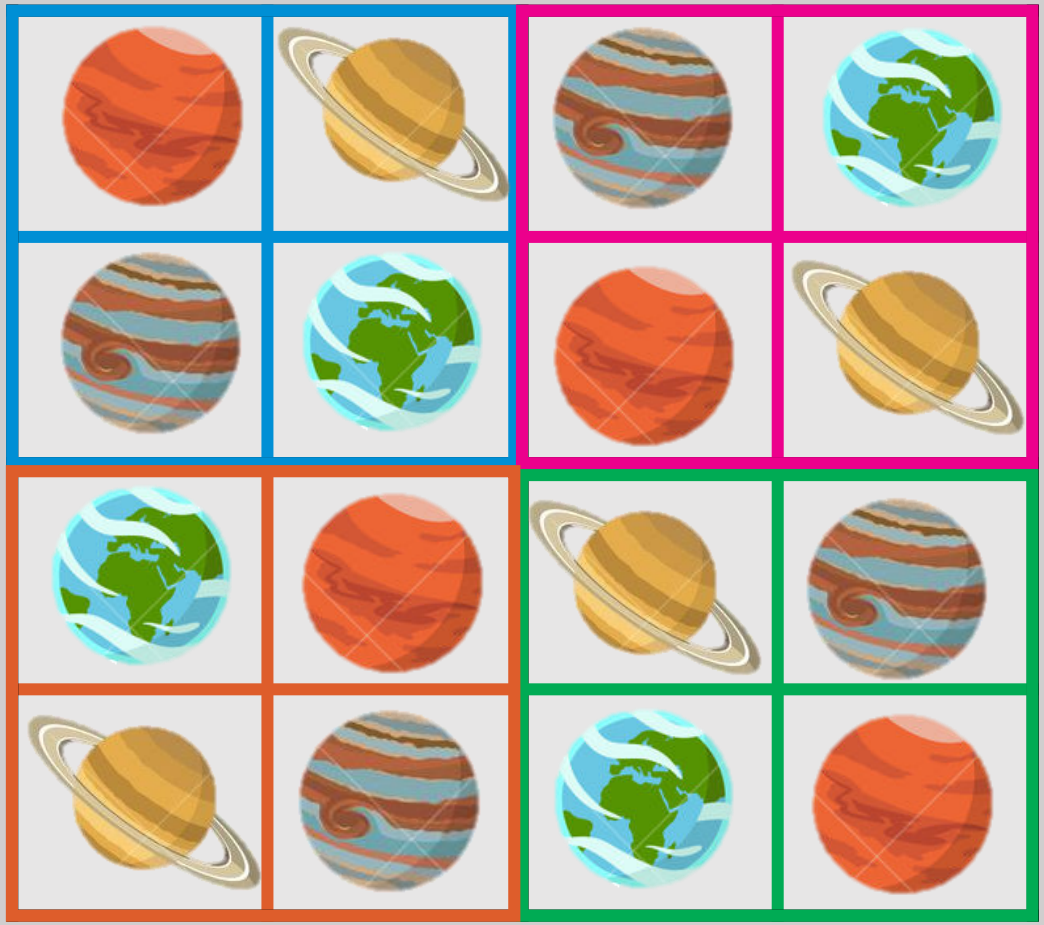

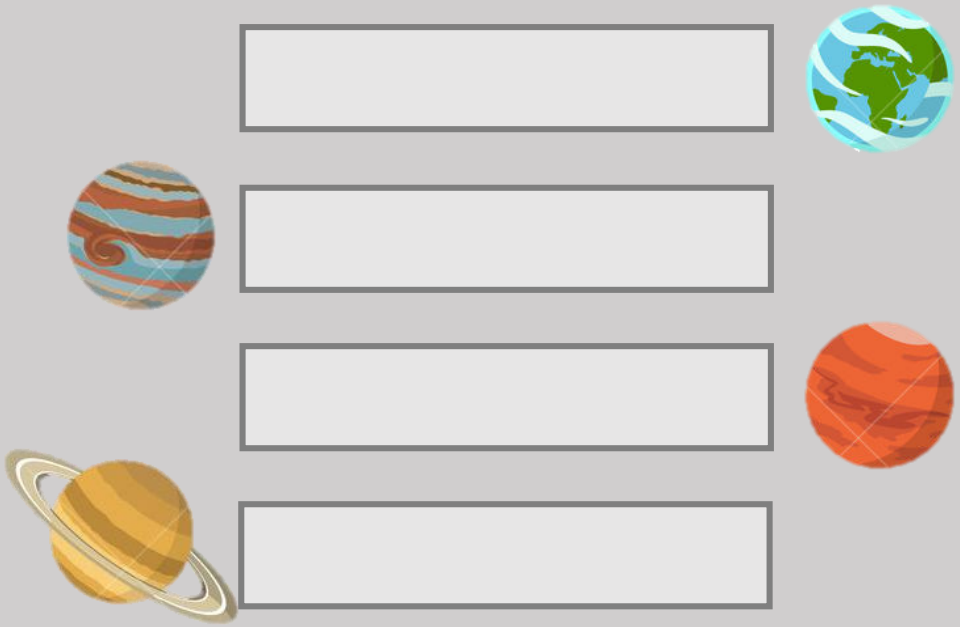

Each row, column and mini grid must contain one of each symbol.

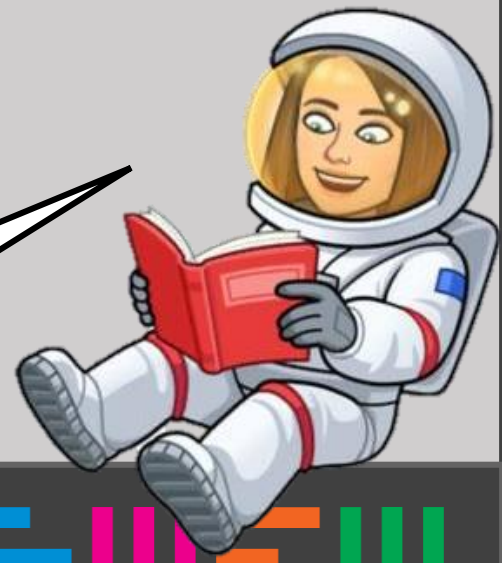

#BSW21 #STEMGlasgow

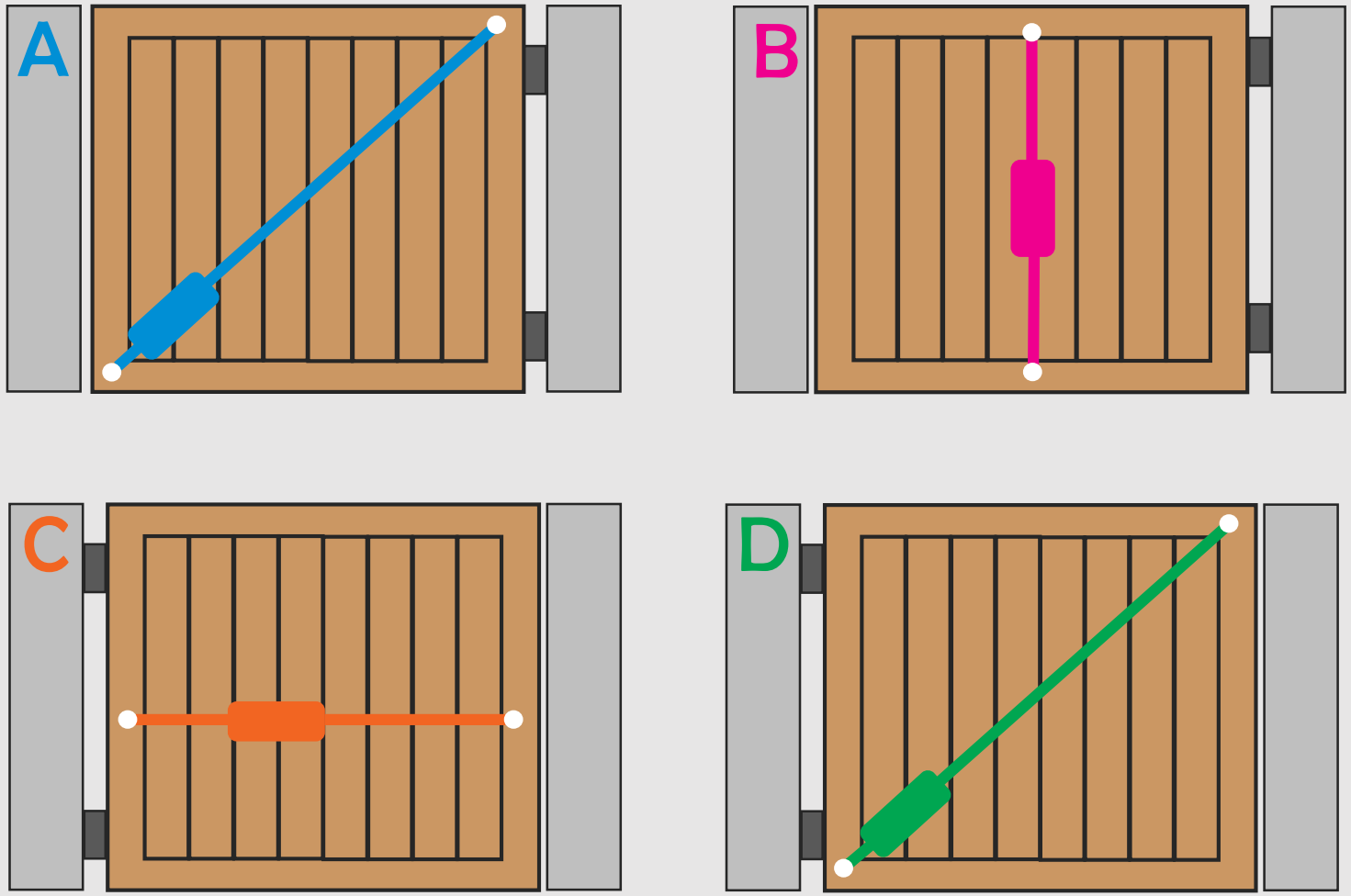

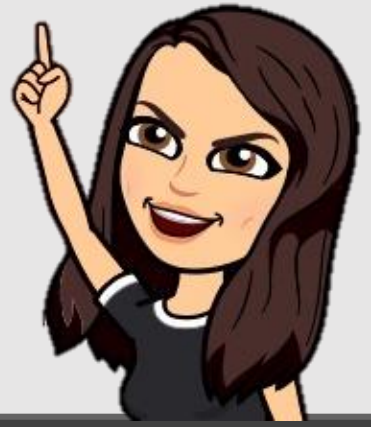

Critical thinking will be needed to solve this #BSW21 challenge. Which device is best suited to support the gate? Tweet your answer using #STEMGlasgow.

Think about the weight distribution of the gate and where additional support would have the biggest impact

#BSW21 #STEMGlasgow

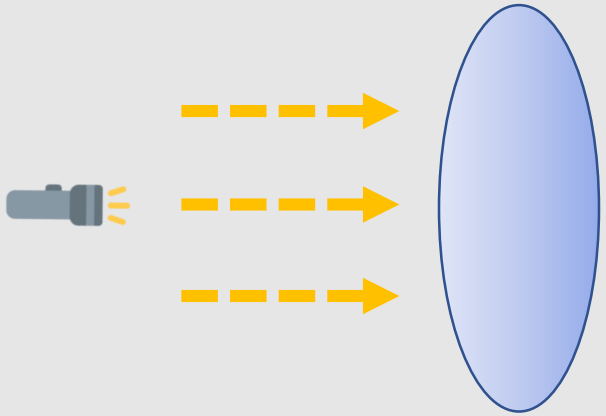

What happens to the light rays from the torch as they pass through each lens? Complete the diagram below, label each lens and tweet your answer using #STEMGlasgow.

Lens type:

Lens type:

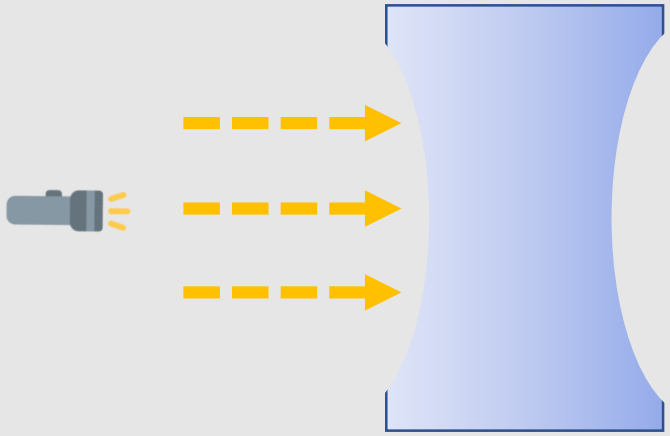

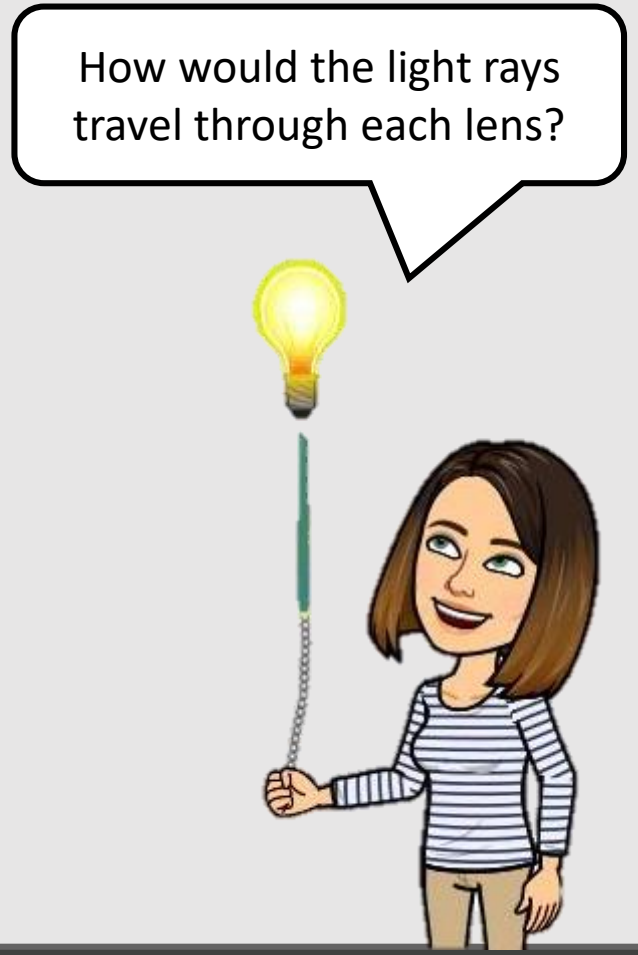

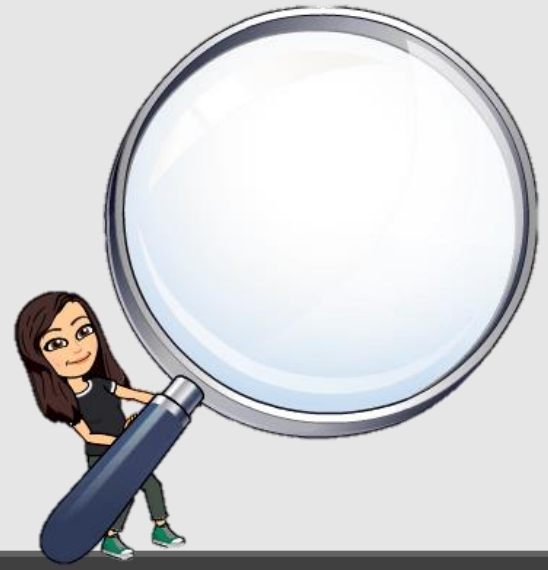

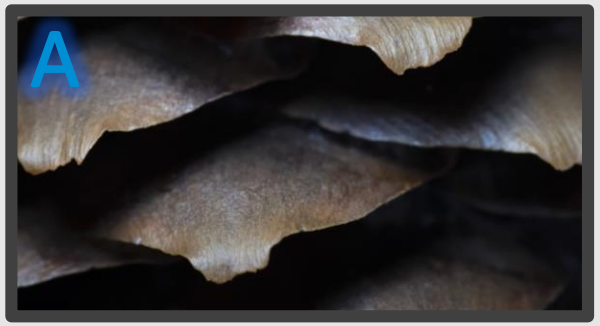

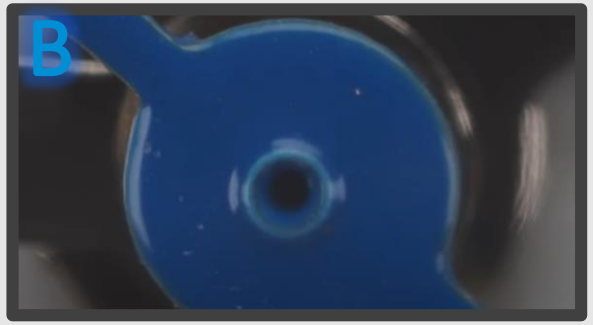

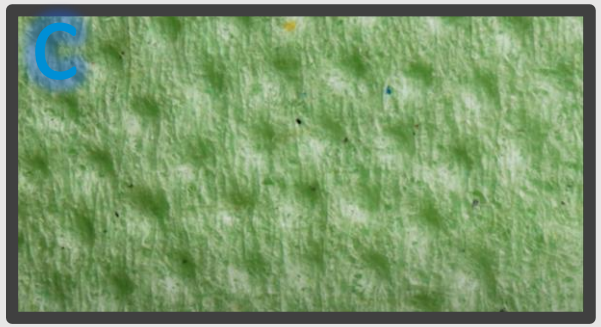

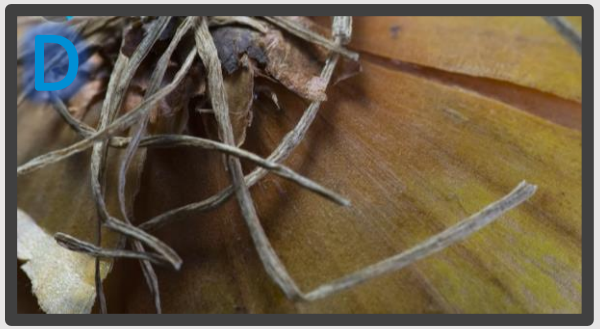

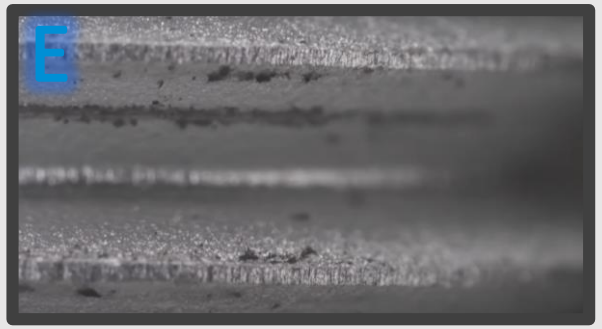

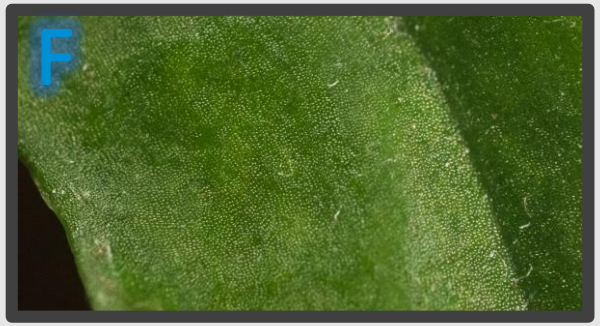

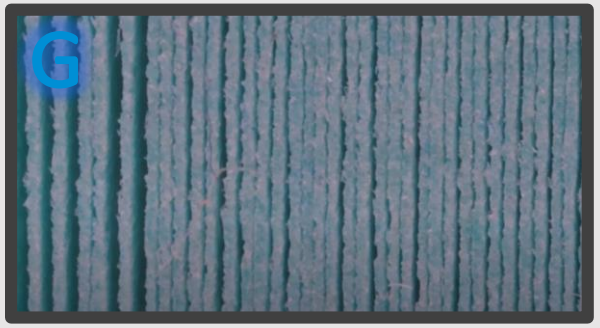

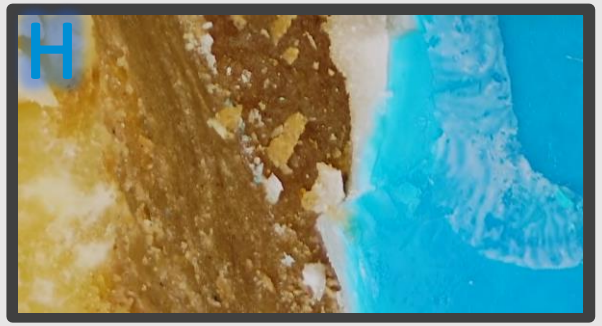

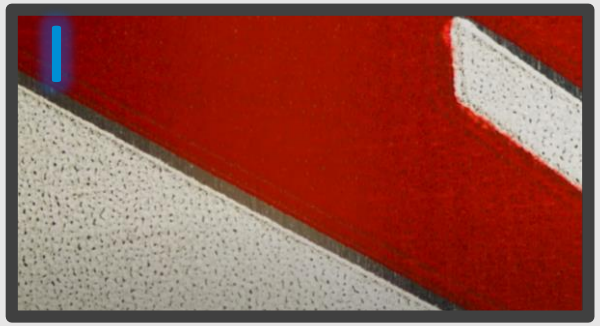

It's topical science Thursday this #BSW21. Look at the magnified images below and try to work out what they are. Tweet your answer using #STEMGlasgow.

Take a close look and help me work out what is in each picture.

#BSW21 #STEMGlasgow

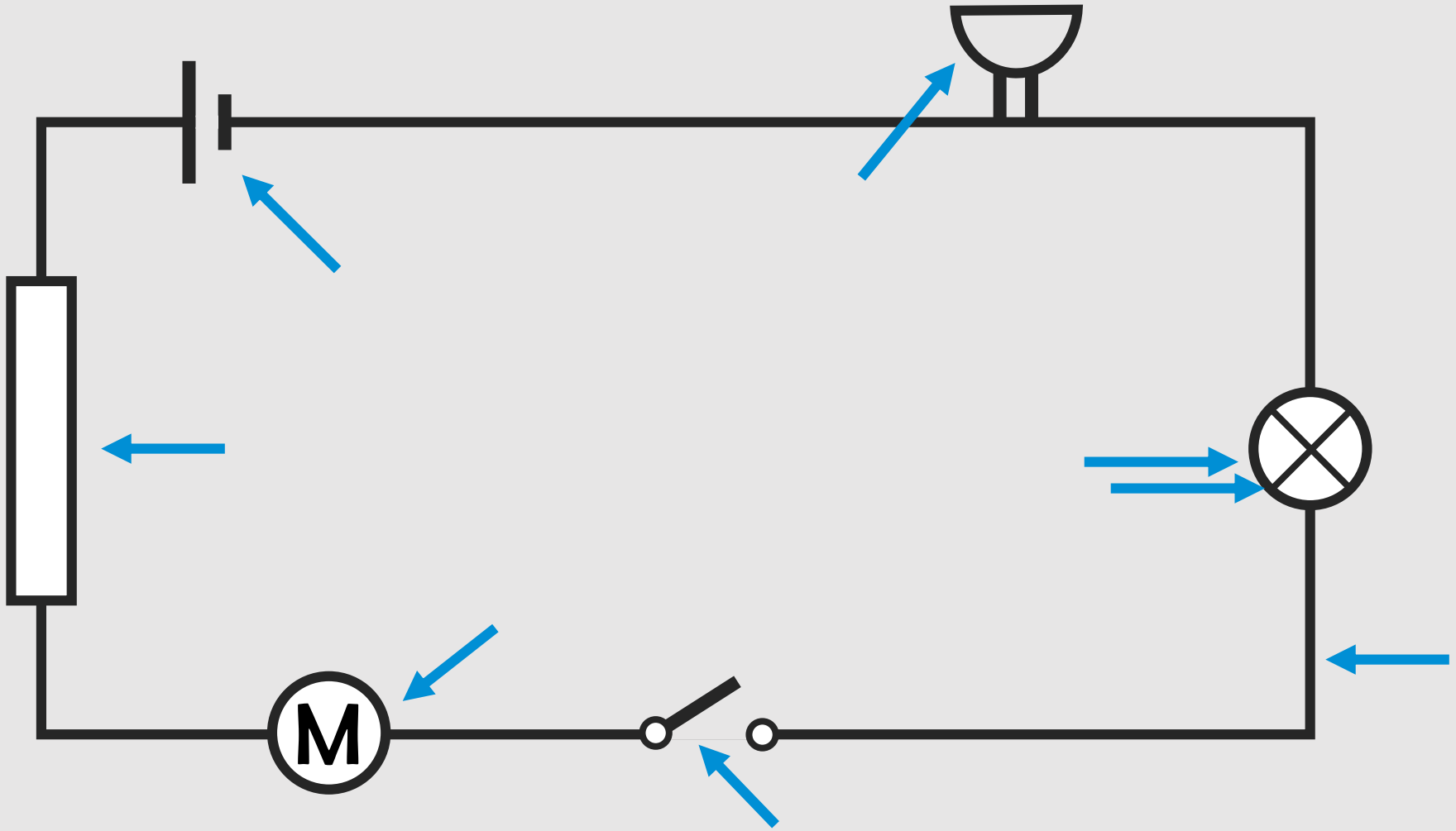

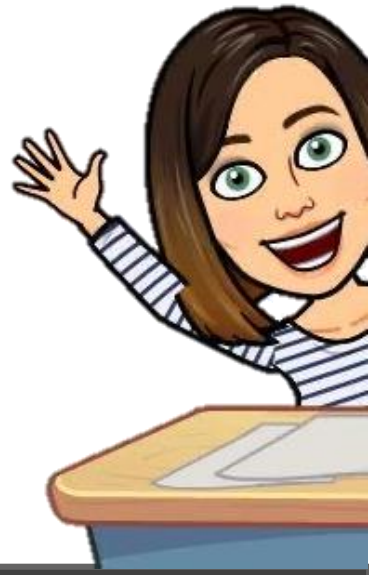

An electrifying #BSW21 challenge today. Look at the diagram below and correctly label each of the electrical circuit symbols. Tweet your answer using #STEMGlasgow.

There are 7 symbols for you to label. Can you get them all?

#BSW21 #STEMGlasgow

Answers

Challenge 1

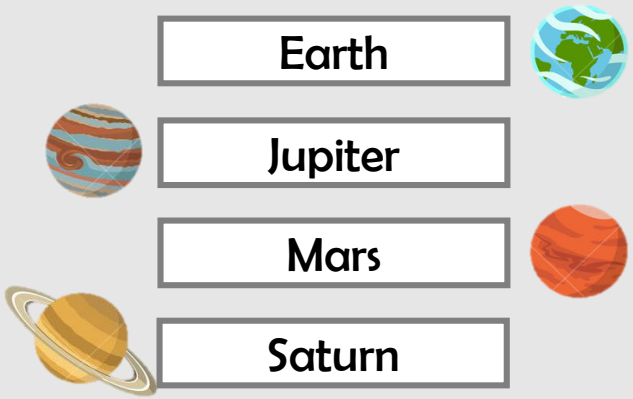

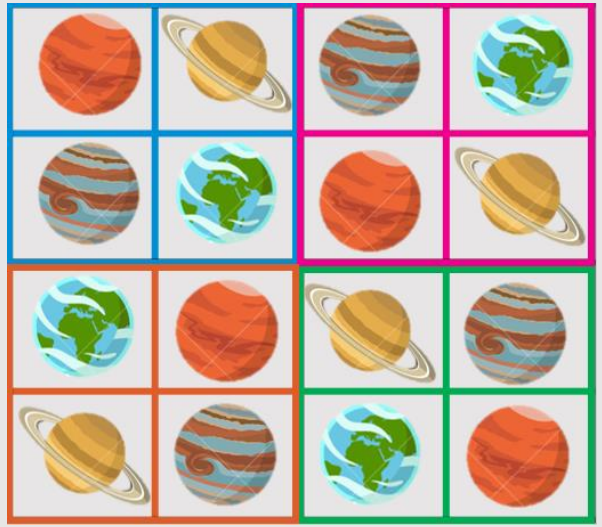

A. (sudoku gird is one possible answer)

Challenge 2

A. D – D shows the best gate design. Bracing should always 'lean into the opening', as the weight of the gate will act downward at the side furthest from the hinge.

Answers

Challenge 3

A.

Lens type: Convex

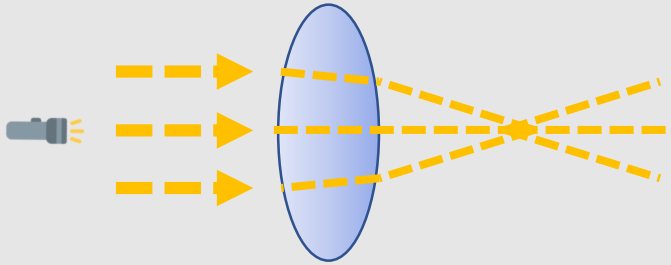

Lens type: Concave

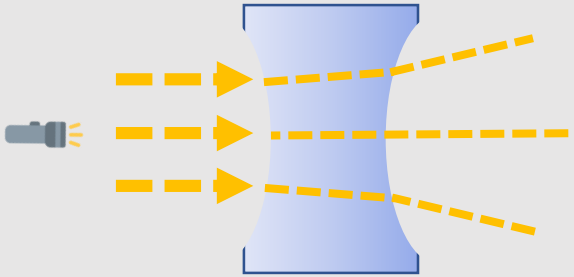

Challenge 4

A.

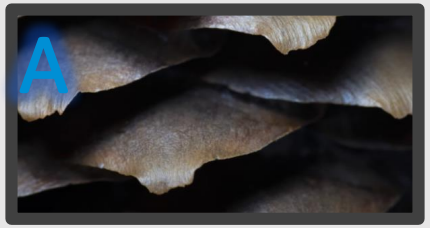

Pine Cone

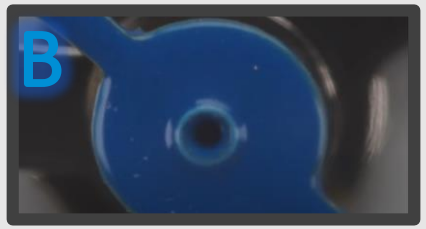

Centre of clock

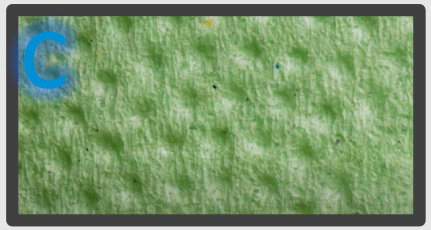

Toilet Tissue

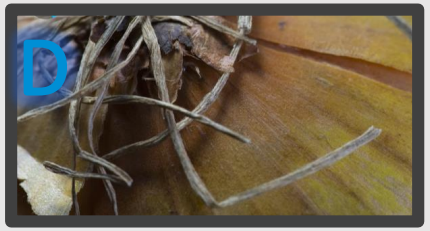

Onion

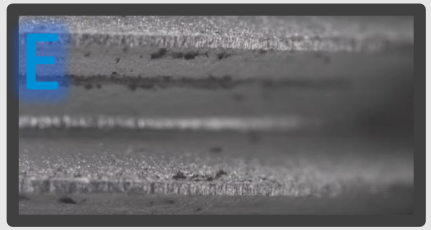

Screw

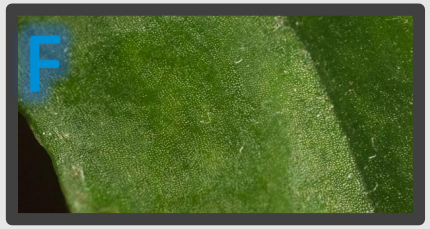

Leaf

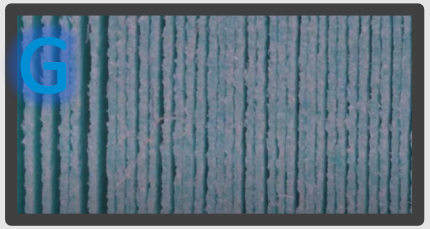

Blue Post It Notes

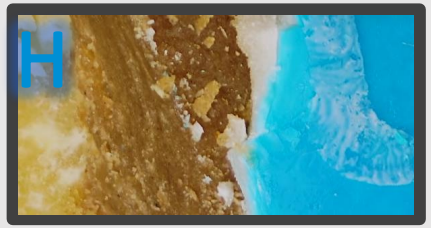

M&M (blue)

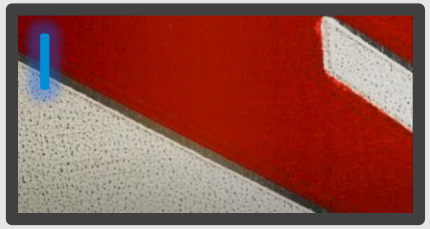

Coca Cola Can

Answers

Challenge 5

A.

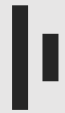 → Cell

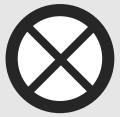 → Lamp

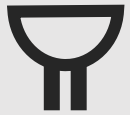 → Buzzer

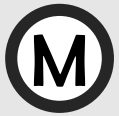 → Motor

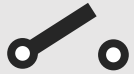 → Switch

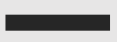 → Wire

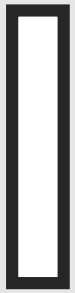 → Resistor